Mengen –

Zähle die Symbole und schreibe die Zahl in das Kästchen.

Was ist mehr? Umkreise die Menge, die größer ist.

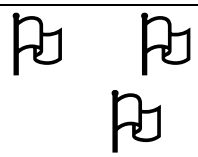	3	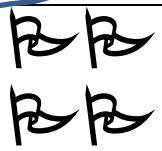	4
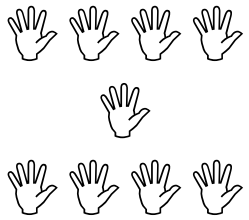		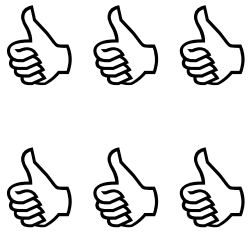	
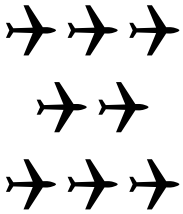		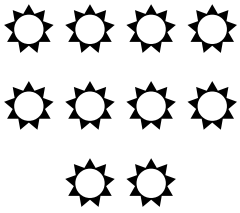	
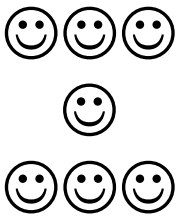		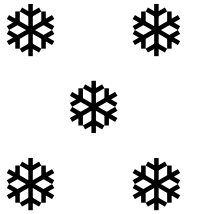	
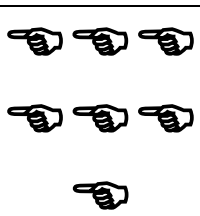		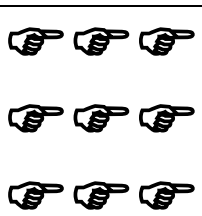	